Cambridge Assessment International Education

Cambridge IGCSE™

CANDIDATE NAME	

CENTER NUMBER						CANDIDATE NUMBER				

MATHEMATICS (US) **0444/41**

Paper 4 (Extended) **May/June 2022**

2 hours 30 minutes

You must answer on the question paper.

You will need: Geometrical instruments

INSTRUCTIONS

- Answer **all** questions.
- Use a black or dark blue pen. You may use an HB pencil for any diagrams or graphs.
- Write your name, center number and candidate number in the boxes at the top of the page.
- Write your answer to each question in the space provided.
- Do **not** use an erasable pen or correction fluid.
- Do **not** write on any bar codes.
- You should use a calculator where appropriate.
- You may use tracing paper.
- You must show all necessary work clearly.
- Give non-exact numerical answers correct to 3 significant figures, or 1 decimal place for angles in degrees, unless a different level of accuracy is specified in the question.
- For π, use either your calculator value or 3.142.

INFORMATION

- The total mark for this paper is 130.
- The number of marks for each question or part question is shown in parentheses [ ].

This document has **20** pages.

DC (CE/SG) 305589/2
© UCLES 2022

Formula List

For the equation	$ax^2 + bx + c = 0$	$x = \dfrac{-b \pm \sqrt{b^2 - 4ac}}{2a}$
Lateral surface area, A, of cylinder of radius r, height h.		$A = 2\pi rh$
Lateral surface area, A, of cone of radius r, sloping edge l.		$A = \pi rl$
Surface area, A, of sphere of radius r.		$A = 4\pi r^2$
Volume, V, of pyramid, base area A, height h.		$V = \frac{1}{3}Ah$
Volume, V, of cone of radius r, height h.		$V = \frac{1}{3}\pi r^2 h$
Volume, V, of sphere of radius r.		$V = \frac{4}{3}\pi r^3$

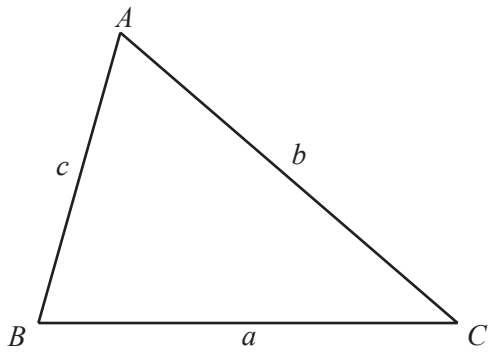

$$\frac{a}{\sin A} = \frac{b}{\sin B} = \frac{c}{\sin C}$$

$$a^2 = b^2 + c^2 - 2bc \cos A$$

$$\text{Area} = \frac{1}{2}bc \sin A$$

1 **(a)** Geeta buys x apples, $(x+7)$ oranges and $(2x-1)$ bananas.
The total number of pieces of fruit Geeta buys is 30.

(i) Find the number of apples Geeta buys.

..... [3]

(ii) The cost of one apple is 15 cents.
The cost of one orange is 18 cents.
The total cost of all the fruit is \$5.55 .

Find the cost, in cents, of one banana.

..... cents [3]

(b) **(i)** Solve.

$$\frac{3w}{16} - 1 = \frac{1}{2}$$

$w =$ ..... [2]

(ii) $$\frac{3(2^{-y})}{16} - 1 = \frac{1}{2}$$

Find the value of y.

$y =$ ..... [2]

2 **(a)** Write down an example of continuous data.

..... [1]

(b) A class of 24 students takes a test.
The table shows their marks.

Mark	6	7	8	9	10
Frequency	1	3	8	3	9

(i) Find

(a) the range,

..... [1]

(b) the mode,

..... [1]

(c) the median.

..... [1]

(ii) A pie chart is drawn to show the information in the table.

Calculate the sector angle for the number of students who scored 10 marks.

..... [2]

(c)

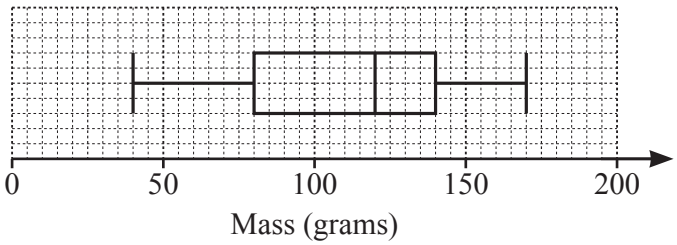

The box plot shows information about the masses, in grams, of some apples.

(i) Find the median.

..... g [1]

(ii) Find the range.

..... g [1]

(iii) Find the interquartile range.

..... g [1]

(d) **(i)** The time, t minutes, spent on homework in one week by each of 200 students is recorded. The table shows the results.

Time (t minutes)	$40 < t \leqslant 60$	$60 < t \leqslant 80$	$80 < t \leqslant 90$	$90 < t \leqslant 100$	$100 < t \leqslant 150$
Frequency	6	10	70	84	30

Calculate an estimate of the mean.

..... min [4]

(ii) A new table with different class intervals is completed.

Time (t minutes)	$40 < t \leqslant 90$	$90 < t \leqslant 150$
Frequency	86	114

On a histogram the height of the bar for the $40 < t \leqslant 90$ interval is 17.2 cm.

Calculate the height of the bar for the $90 < t \leqslant 150$ interval.

..... cm [2]

3 **(a)** Alex, Bobbie and Chris share strawberries in the ratio Alex : Bobbie : Chris = 3 : 2 : 2.
Chris receives 12 strawberries.

Calculate the total number of strawberries shared.

..... [2]

(b) In a sale, a shop reduces all prices by 12%.

(i) Dina buys a book which has an original price of \$6.50 .

Calculate how much Dina pays for the book.

\$ ..... [2]

(ii) Elu pays \$11 for a toy.

Calculate the original price of the toy.

\$ ..... [2]

(c) Feri invests some money.
The rate of interest for the first year is 2.5%.
At the end of the second year the overall percentage increase of Feri's investment is 6.6%.

Find the rate of interest for the second year.

..... % [2]

(d) Each day the mass of a radioactive substance decays at a rate of 2% of its mass on the previous day.
The initial mass is 80 g.

(i) Find the mass at the end of 5 days.

..... g [2]

(ii) Find how many **more** whole days, after day 5, it takes for the mass to reduce to less than 67 g.

..... [3]

4 $f(x) = 2x - 1$ $g(x) = 3x - 2$ $h(x) = \frac{1}{x},\ x \neq 0$ $j(x) = 5^x$

(a) Find

(i) $f(2)$,

..... [1]

(ii) $gf(2)$.

..... [1]

(b) Find $g^{-1}(x)$.

$g^{-1}(x) =$ ..... [2]

(c) Find x when $h(x) = j(-2)$.

$x =$ ..... [2]

(d) Write $f(x) - h(x)$ as a single fraction.

..... [2]

(e) Find the value of $\mathrm{jj}(2)$.

..... [1]

(f) Find x when $\mathrm{j}^{-1}(x) = 4$.

$x =$ ..... [2]

5

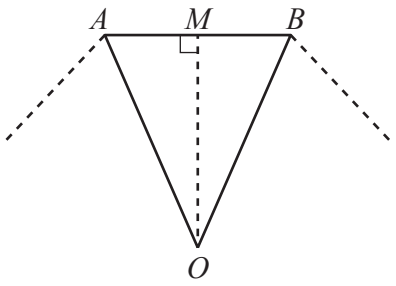

(a) *ABCDEFGH* is a regular octagon with sides of length 6 cm.
The diagram shows part of the octagon.
O is the center of the octagon and *M* is the midpoint of *AB*.

NOT TO SCALE

(i) **(a)** Show that angle *OAM* is 67.5°.

[2]

(b) Calculate the area of the octagon.

..... cm^2 [4]

(ii) Find the area of the circle that passes through the vertices of the octagon.

..... cm^2 [3]

(b)

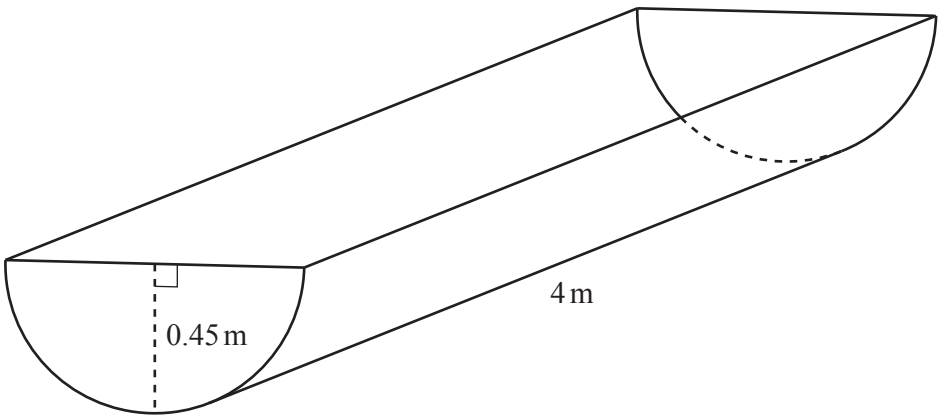

NOT TO SCALE

The diagram shows a horizontal container for water with a uniform cross-section.
The cross-section is a semicircle.
The radius of the semicircle is 0.45 m and the length of the container is 4 m.

(i) Calculate the volume of the container.

..... m^3 [2]

(ii)

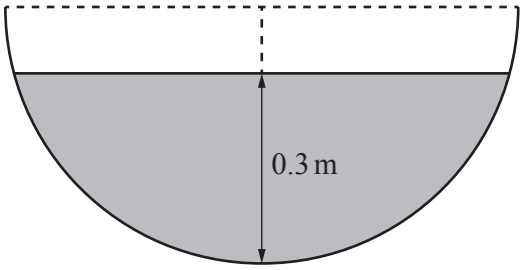

NOT TO SCALE

The greatest depth of the water in the container is 0.3 m.
The diagram shows the cross-section.

Calculate the number of liters of water in the container.
Give your answer correct to the nearest integer.

..... liters [6]

6 (a)

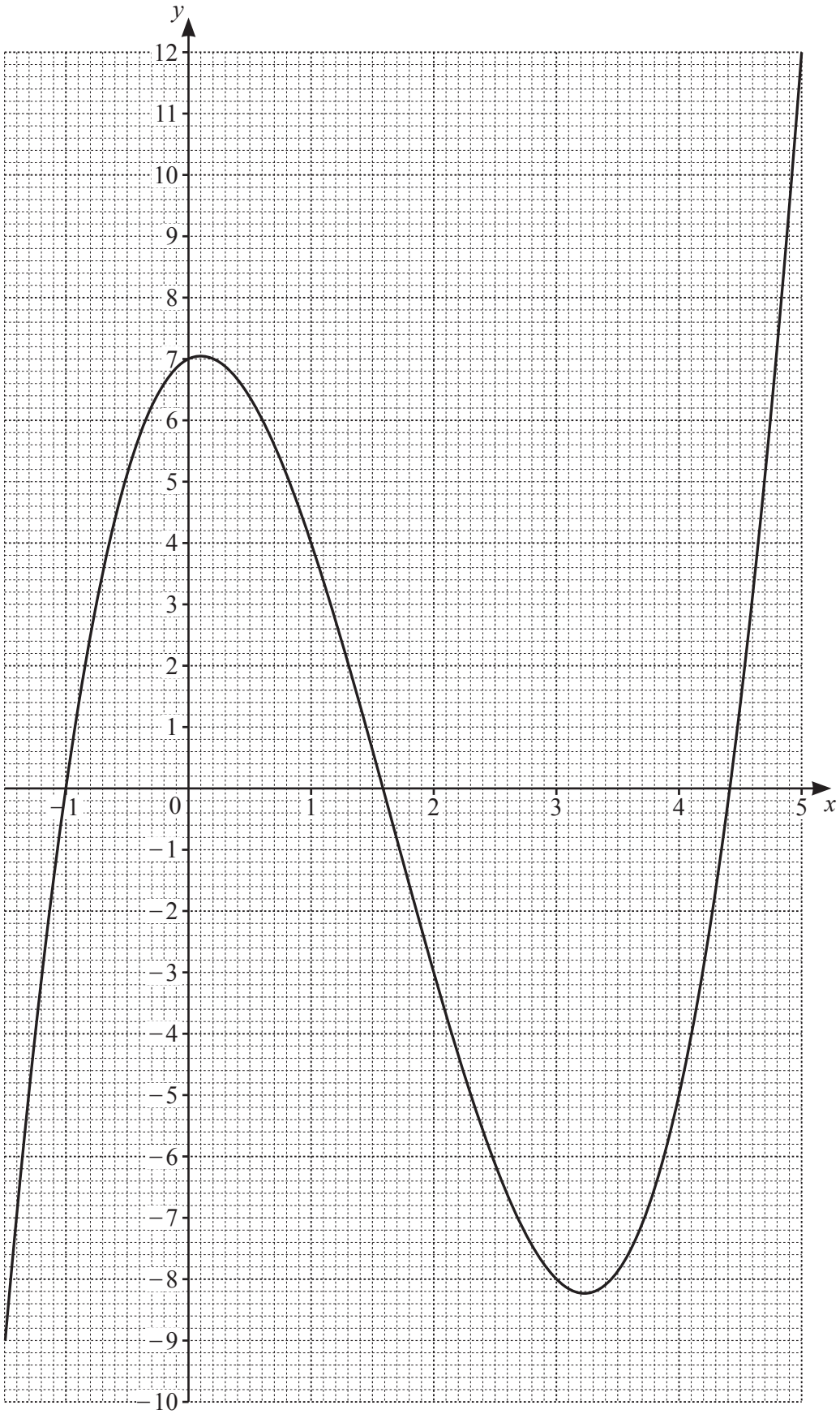

The diagram shows the graph of $y = \mathrm{f}(x)$ for $-1.5 \leqslant x \leqslant 5$.

(i) Find $\mathrm{f}(2)$.

..... [1]

(ii) Solve the equation $\mathrm{f}(x) = 0$ for $-1.5 \leqslant x \leqslant 5$.

$x =$ ..... or $x =$ ..... or $x =$ ..... [3]

(iii) $\mathrm{f}(x) = k$ has three solutions for $-1.5 \leqslant x \leqslant 5$ where k is an integer.

Find the smallest possible value of k.

$k =$ ..... [1]

(iv) By drawing a suitable straight line solve the equation $\mathrm{f}(x) = 10 - 2x$.

$x =$ ..... [3]

(v) On the grid, draw a line $y = mx$ so that $\mathrm{f}(x) = mx$ has exactly one solution for $-1.5 \leqslant x \leqslant 5$. [2]

(b) Line L passes through the point $(4, -1)$ and is perpendicular to the line $y = 2x + 5$.

Work out the equation of line L, giving your answer in the form $y = mx + b$.

$y =$ ..... [4]

7

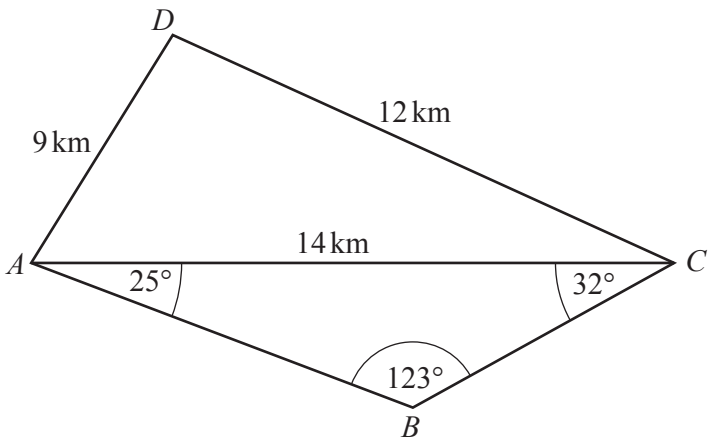

NOT TO SCALE

(a) Calculate angle ACD.

Angle ACD = ... [4]

(b) Show that $BC = 7.05$ km, correct to 2 decimal places.

[3]

(c) Calculate the shortest distance from B to AC.

..... km [3]

(d) Calculate the length of the straight line BD.

$BD =$ ..... km [4]

(e) C is due east of A.

Find the bearing of D from C.

..... [2]

8 **(a)**

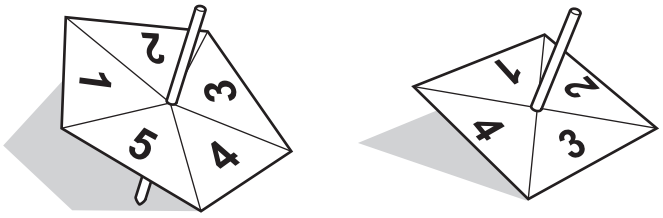

Spinner A Spinner B

The diagram shows two fair spinners.
Spinner A is numbered 1, 2, 3, 4, 5 and spinner B is numbered 1, 2, 3, 4.
The two spinners are spun and the two scores are added.

(i) Draw a possibility diagram to show all the possible totals.

[2]

(ii) Find the probability that the total of the two numbers is

(a) 7,

..... [1]

(b) a square number,

..... [1]

(c) less than 10.

..... [1]

(iii) The two spinners are spun 60 times.

Calculate the expected number of times the total is 7.

..... [1]

(b) When a coin is tossed it is equally likely to show heads or tails.
When a die is rolled it is equally likely to show a 1, 2, 3, 4, 5 or 6.

(i) The die is rolled.

Find the probability that the die shows 4.

..... [1]

(ii) The coin is tossed and the die is rolled.

(a) Find the probability that the coin shows tails **and** the die shows 4.

..... [2]

(b) Find the probability that the coin shows tails **or** the die shows 4.

..... [2]

(c) When the weather is fine, the probability that Jodie goes swimming is $\frac{4}{5}$.

When the weather is not fine, the probability that Jodie goes swimming is $\frac{1}{10}$.

The probability that the weather will be fine tomorrow is $\frac{2}{3}$.

Find the probability that Jodie goes swimming tomorrow.

..... [3]

9 (a)

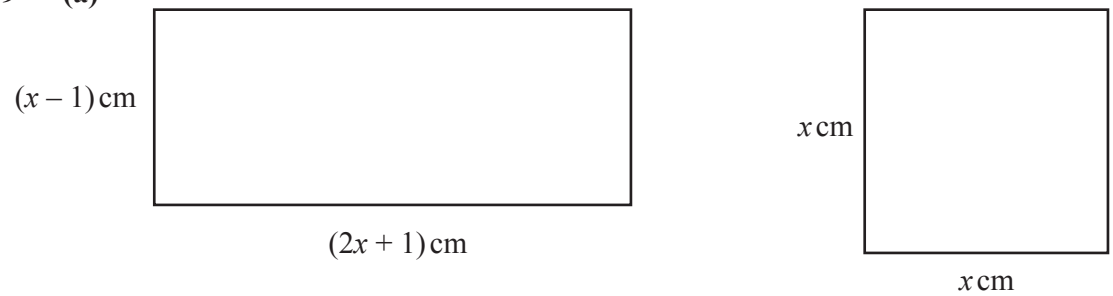

The area of the rectangle is $29\,\text{cm}^2$ greater than the area of the square.
The difference between the perimeters of the two shapes is k cm.

Find the value of k.
You must show all your work.

$k =$ ..... [6]

(b)

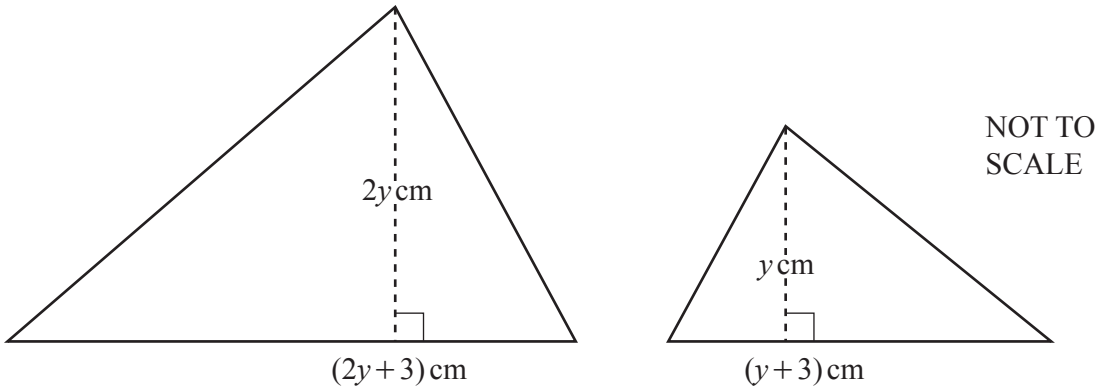

The area of the larger triangle is $2\,\text{cm}^2$ greater than the area of the smaller triangle.

(i) Show that $3y^2 + 3y - 4 = 0$.

[4]

(ii) Find the area of the smaller triangle.
You must show all your work.

..... cm^2 [4]

Question 10 is printed on the next page.

10 **(a)** Solve the system of linear equations.

$$2p + q = 2$$
$$p - q = -\frac{1}{2}$$

$p =$ .....

$q =$ ..... [2]

(b) Hence, for $0° \leqslant u \leqslant 360°$ and $0° \leqslant v \leqslant 360°$, solve this system of equations.

$$2\sin u + \cos v = 2$$
$$\sin u - \cos v = -\frac{1}{2}$$

$u =$ ..... or $u =$ .....

$v =$ ..... or $v =$ ..... [4]

Permission to reproduce items where third-party owned material protected by copyright is included has been sought and cleared where possible. Every reasonable effort has been made by the publisher (UCLES) to trace copyright holders, but if any items requiring clearance have unwittingly been included, the publisher will be pleased to make amends at the earliest possible opportunity.

To avoid the issue of disclosure of answer-related information to candidates, all copyright acknowledgements are reproduced online in the Cambridge Assessment International Education Copyright Acknowledgements Booklet. This is produced for each series of examinations and is freely available to download at www.cambridgeinternational.org after the live examination series.

Cambridge Assessment International Education is part of Cambridge Assessment. Cambridge Assessment is the brand name of the University of Cambridge Local Examinations Syndicate (UCLES), which is a department of the University of Cambridge.

© UCLES 2022